EJERCICIOS DE TONALIDADES 7

Escribe en cada cuadro la tonalidad Mayor y menor correspondiente.

A 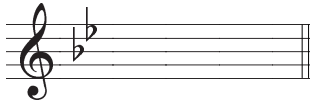

B 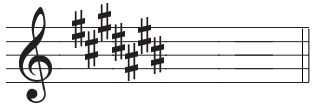

C 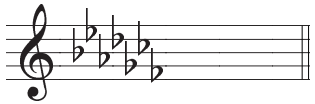

D 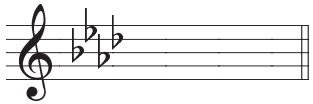

E 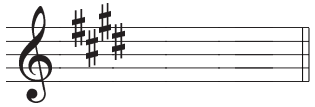

F 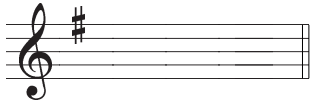

Escribe las armaduras correspondientes a la tonalidad indicada.

G 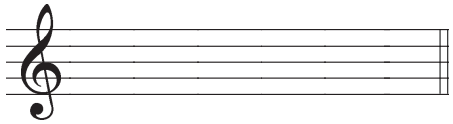 Fa sostenido Mayor

H 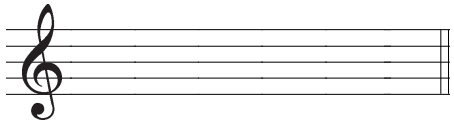 Mi bemol menor

I 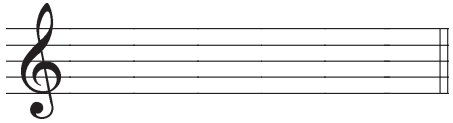 Do Mayor

J 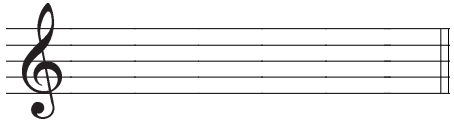 Do bemol Mayor