EJERCICIOS DE TONALIDADES 4

Escribe en cada cuadro la tonalidad Mayor y menor correspondiente.

A 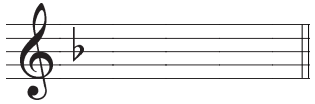

B 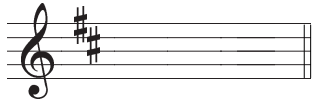

C 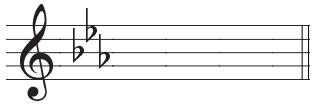

D 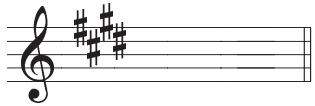

E 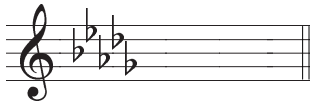

F 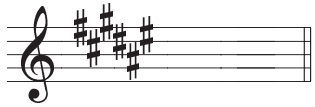

Escribe las armaduras correspondientes a la tonalidad indicada.

G 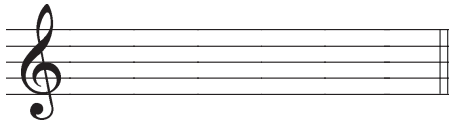 La bemol menor

H 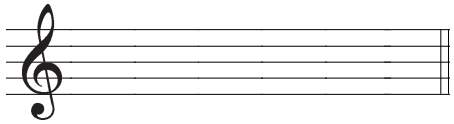 Si bemol Mayor

I 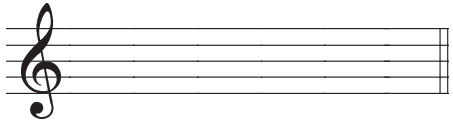 Sol sostenido menor

J 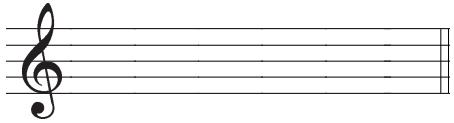 Do sost. Mayor