EJERCICIOS DE TONALIDADES 3

Escribe en cada cuadro la tonalidad Mayor y menor correspondiente.

A 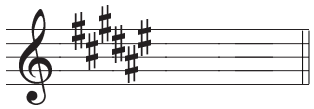

B 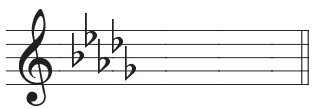

C 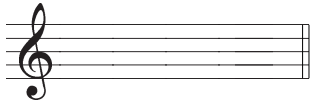

D 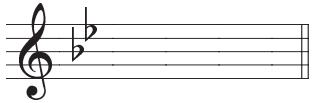

E 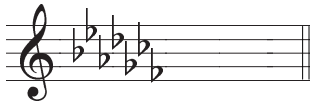

F 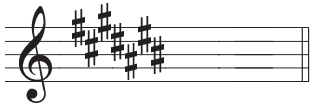

Escribe las armaduras correspondientes a la tonalidad indicada.

G 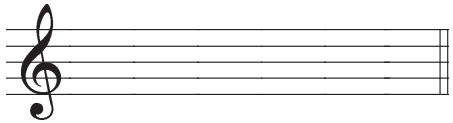 Si menor

H 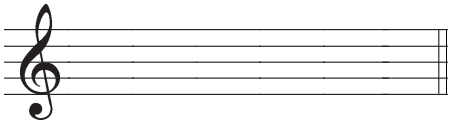 Mi menor

I 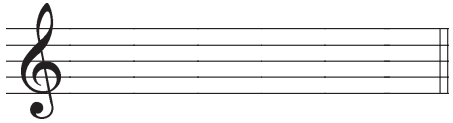 La Mayor

J 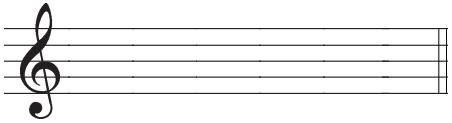 Mi bemol Mayor