EJERCICIOS DE TONALIDADES 1

Escribe en cada cuadro la tonalidad Mayor y menor correspondiente.

A 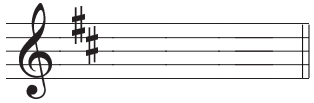

B 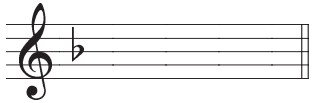

C 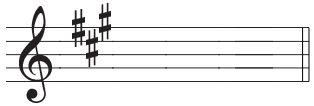

D 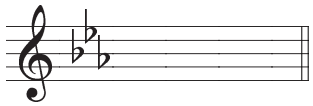

E 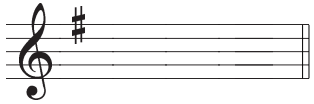

F 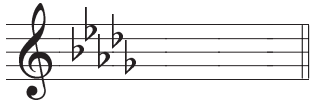

Escribe las armaduras correspondientes a la tonalidad indicada.

G 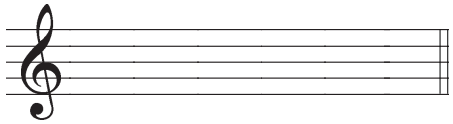 Sol menor

H 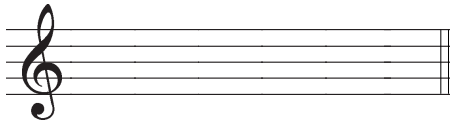 Mi Mayor

I 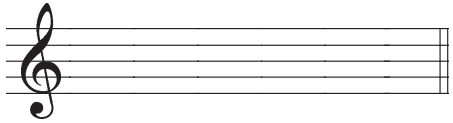 Re bemol Mayor

J 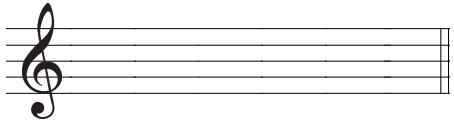 Fa menor